ZAMANLARI BULALIM

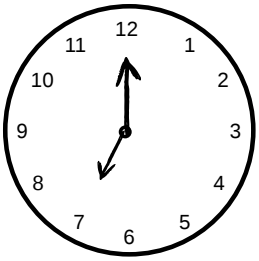

Saat üzerinde gösterilen zamanları ve okunuşlarını örnekteki gibi yazalım.

YAZILIŞI: 07.00

OKUNUŞU: Saat yedi

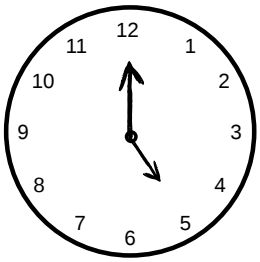

YAZILIŞI: _____

OKUNUŞU: _____

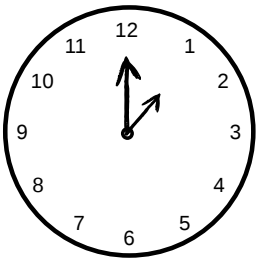

YAZILIŞI: _____

OKUNUŞU: _____

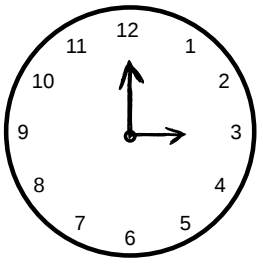

YAZILIŞI: _____

OKUNUŞU: _____

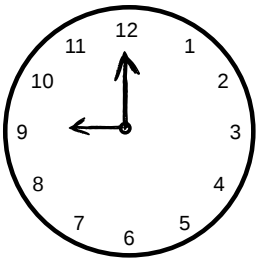

YAZILIŞI: _____

OKUNUŞU: _____

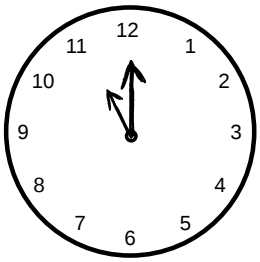

YAZILIŞI: _____

OKUNUŞU: _____

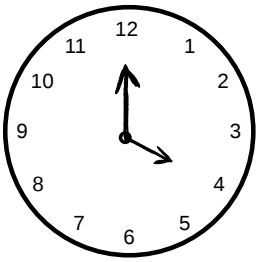

YAZILIŞI: _____

OKUNUŞU: _____

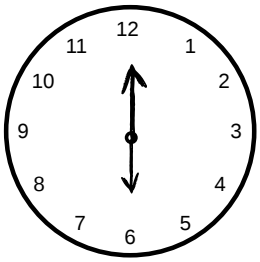

YAZILIŞI: _____

OKUNUŞU: _____

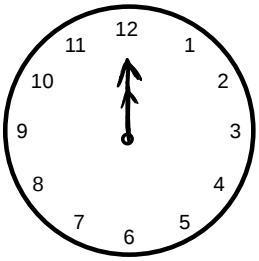

YAZILIŞI: _____

OKUNUŞU: _____

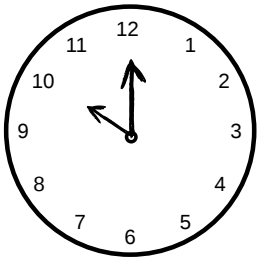

YAZILIŞI: _____

OKUNUŞU: _____

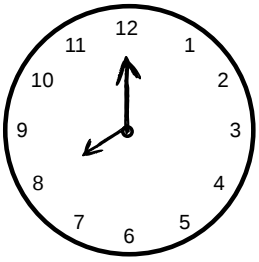

YAZILIŞI: _____

OKUNUŞU: _____

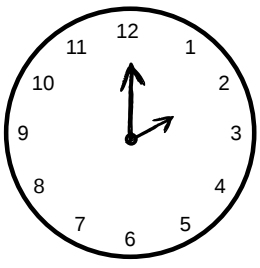

YAZILIŞI: _____

OKUNUŞU: _____

www.eglenerekogrenelim.com

Verilen zamanları saat üzerinde çizerek gösterelim.

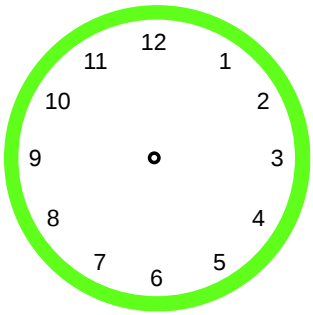

11:00

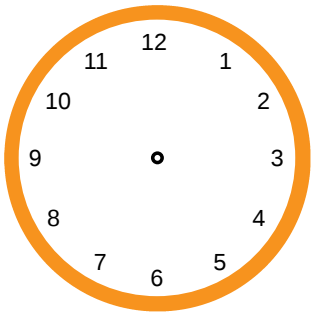

02:00

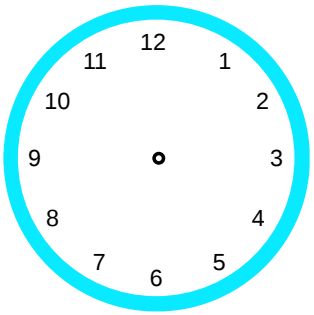

05:00

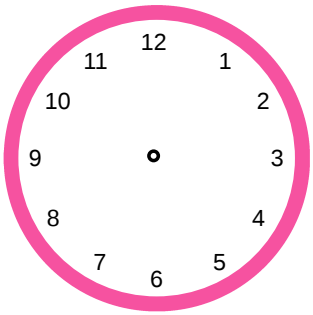

08:00

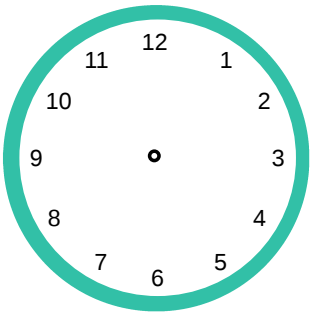

03:00

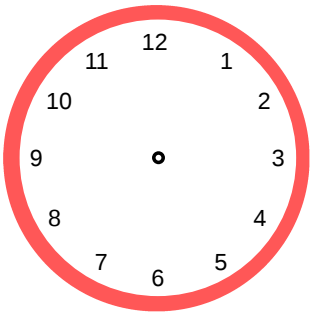

10:00

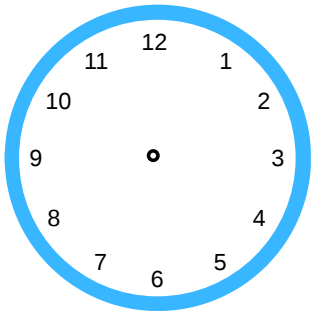

12:00

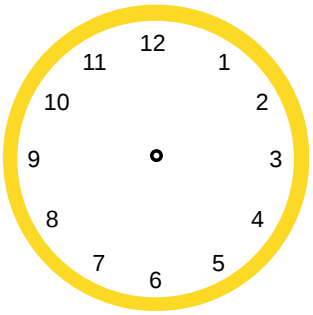

09:00

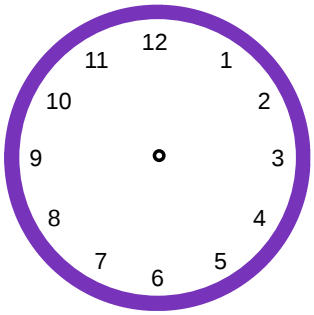

04:00

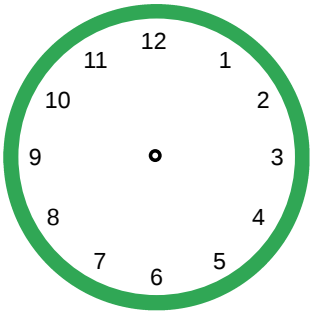

07:00

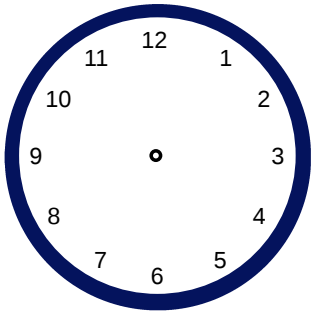

01:00

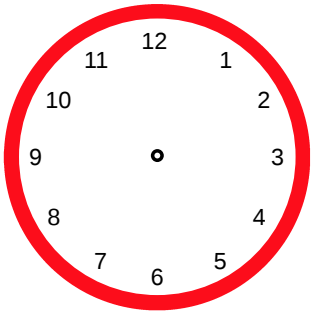

06:00

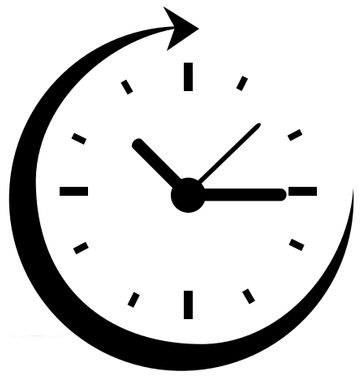

TAM SAATLERİ ÖĞRENİYORUM

Boşlukları uygun zamanları yazarak dolduralım.

Analog	Dijital	Yazılışı
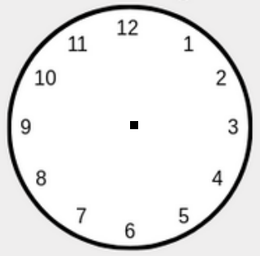	.	Saat dört
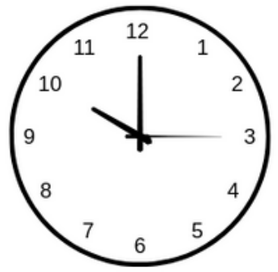	.	
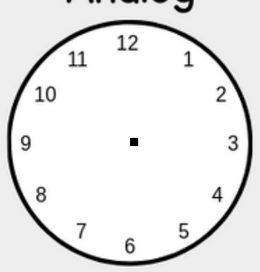	12.00	
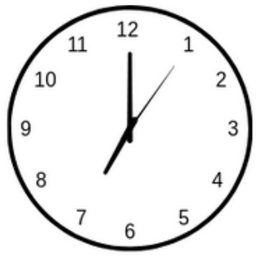	.	
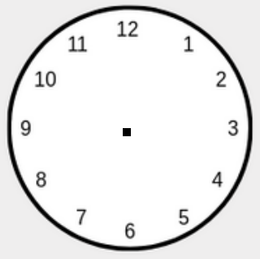	.	Saat dokuz

Analog	Dijital	Yazılışı
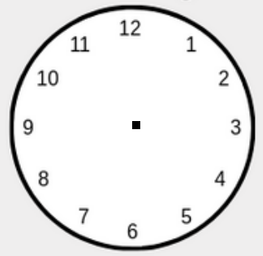	11.00	
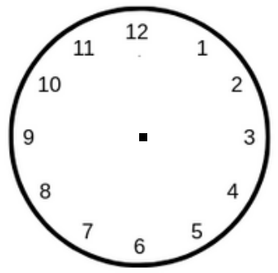	.	Saat altı
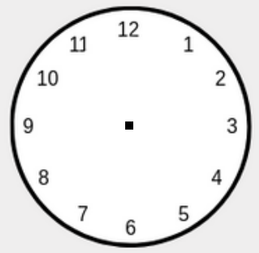	02.00	
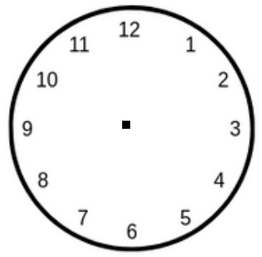	.	Saat beş
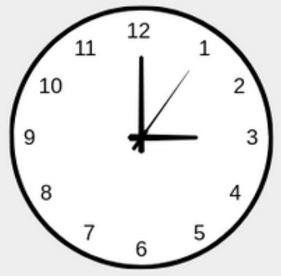	.	

www.eglenerekogrenelim.com