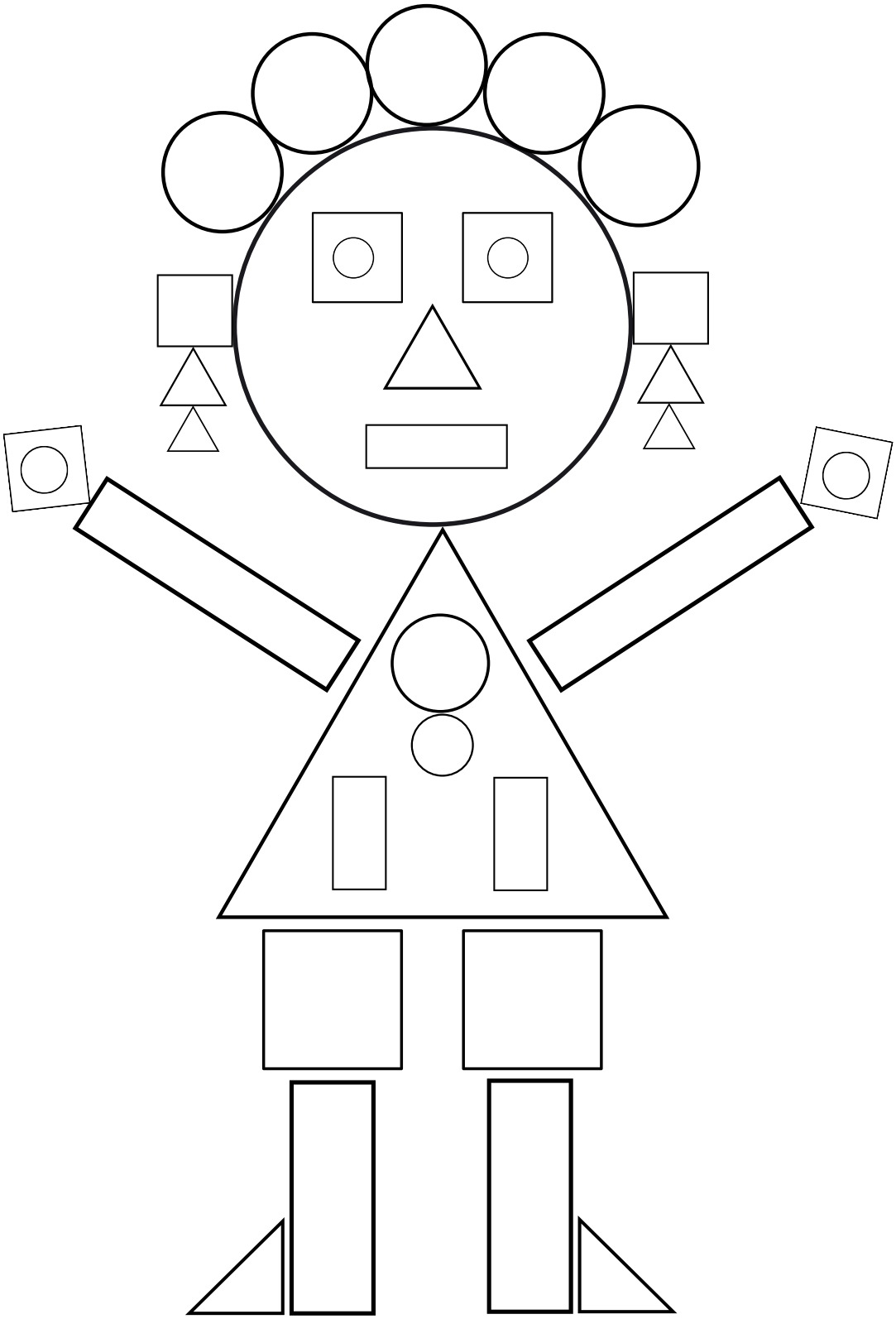

Renk	Şekil	Şeklin Adı	Sayısı
Yeşil	△		
Mavi	□		

Renk	Şekil	Şeklin Adı	Sayısı
Sarı	○		
Kırmızı	▭		

esra_ögretmenimm

esra_ögretmenimm

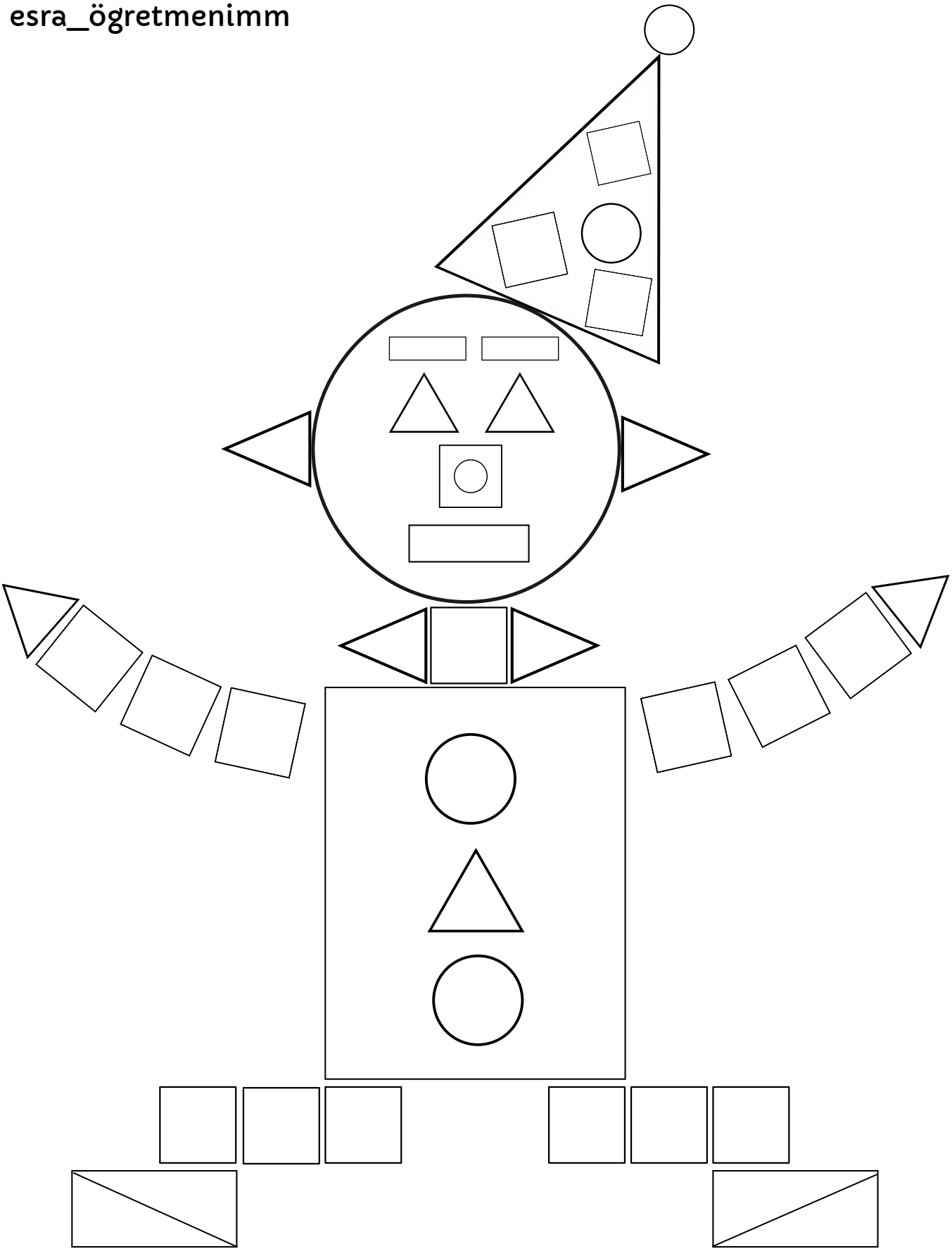

Renk	Şekil	Şeklin Adı	Sayısı
Kırmızı	△		
Mavi	□		

Renk	Şekil	Şeklin Adı	Sayısı
Yeşil	○		
Sarı	▭		

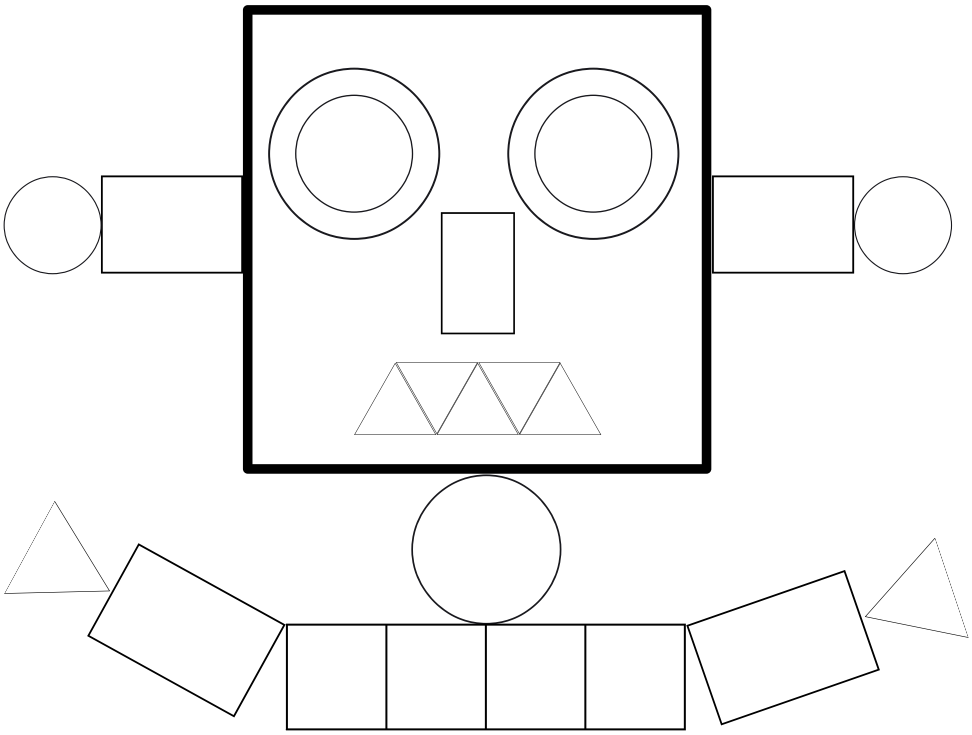

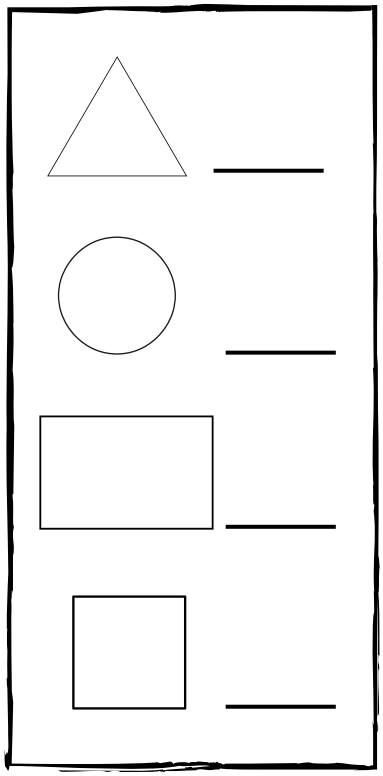

KAÇ TANE?

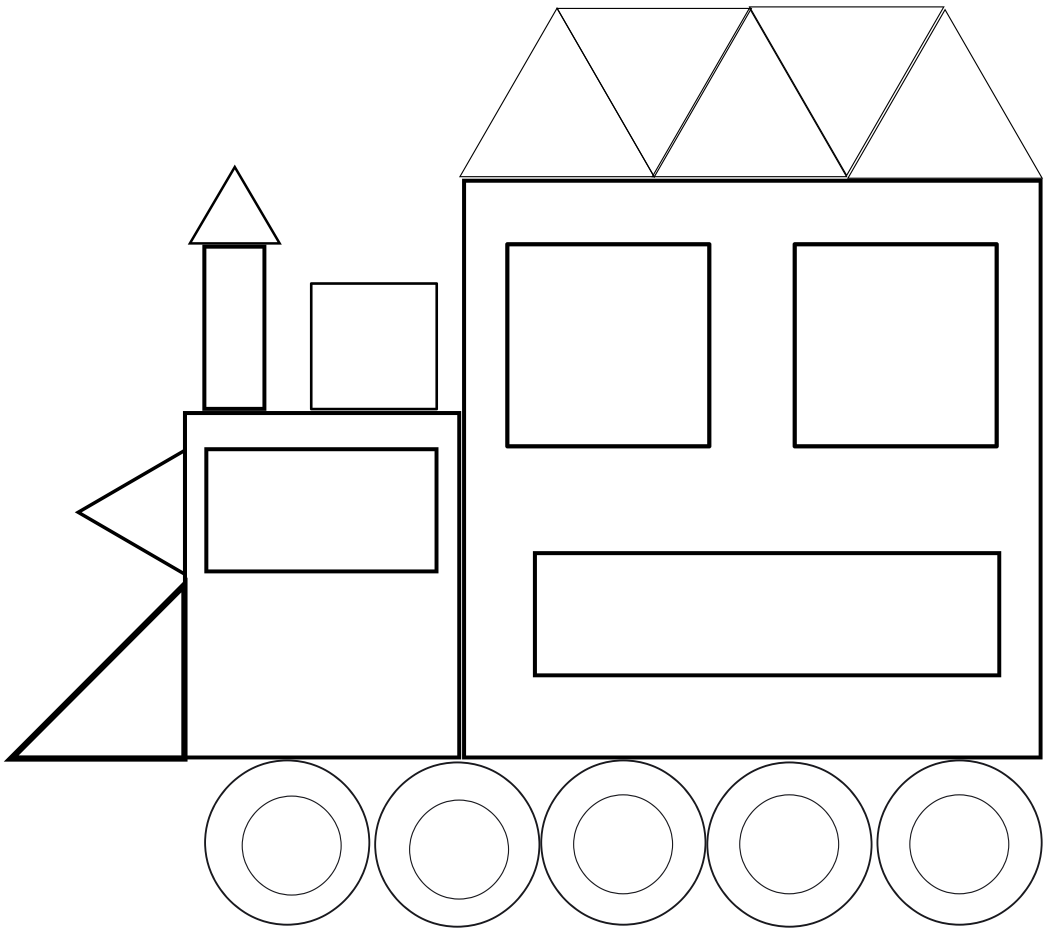

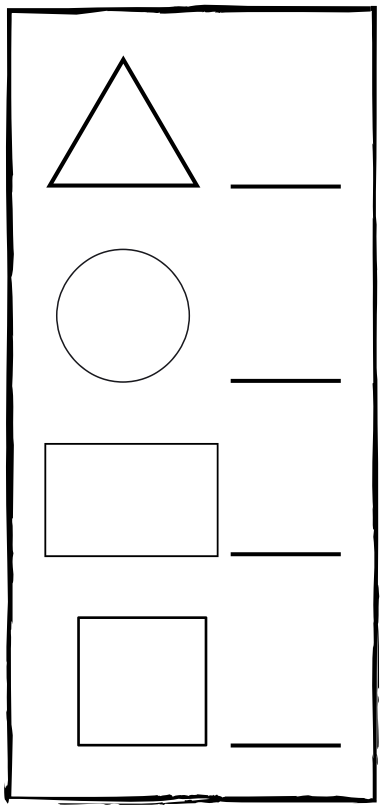

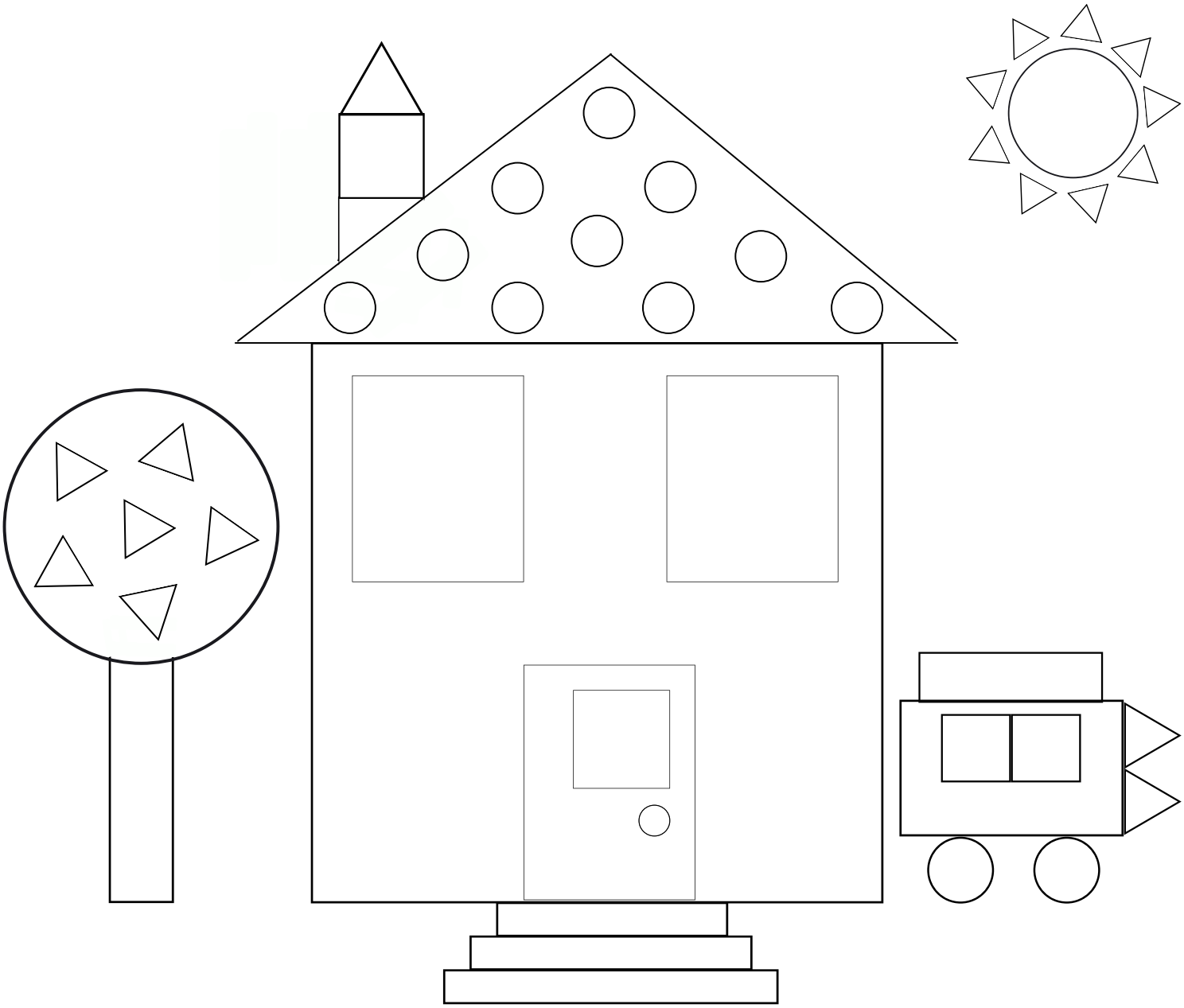

→ turuncu → sarı → mavi → yeşil

Kaç tane kare kullanılmıştır?

Kaç tane çember kullanılmıştır?

Kaç tane üçgen kullanılmıştır?

Kaç tane dikdörtgen kullanılmıştır?

En az hangi şekil kullanılmıştır?

En çok hangi şekil kullanılmıştır?

@esra_ogretmenimm

GEOMETRİK ŞEKİLLERİN SAYISINI BULALIM

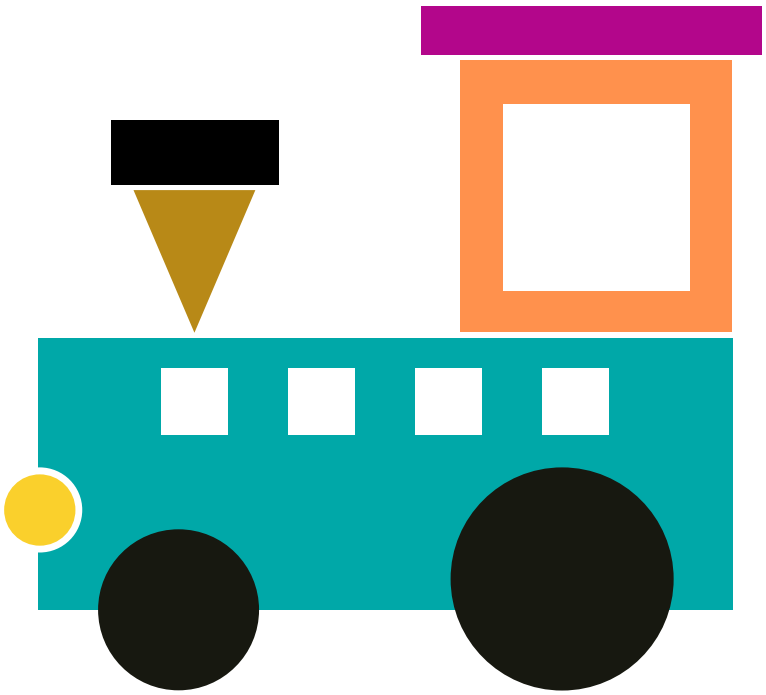

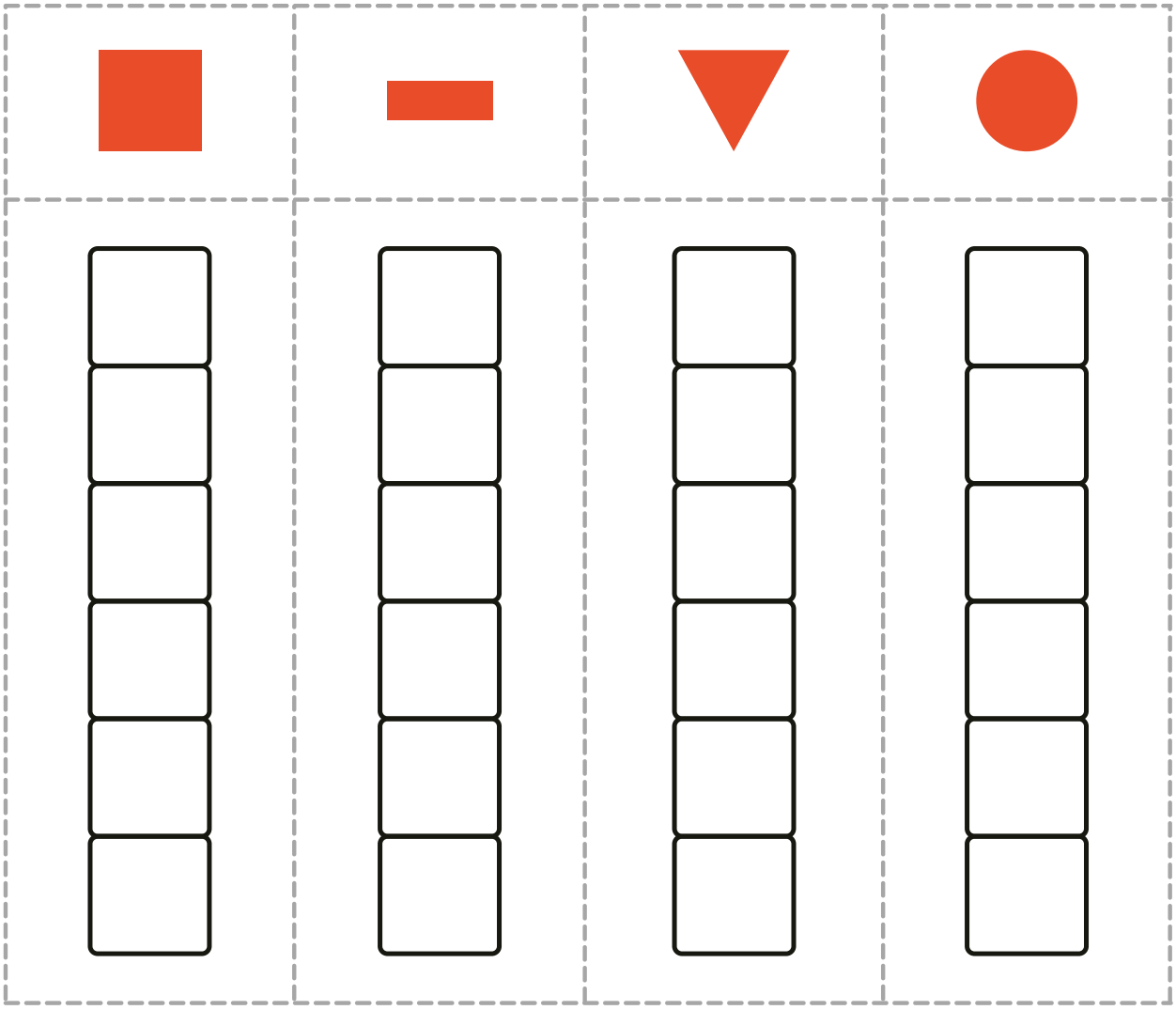

Resimdeki şekilleri bul ve şekillerin sayısı kadar kutu boya.

@esra_ogretmenimm