Ad Soyad: .....

# DESTE VE DÜZİNE

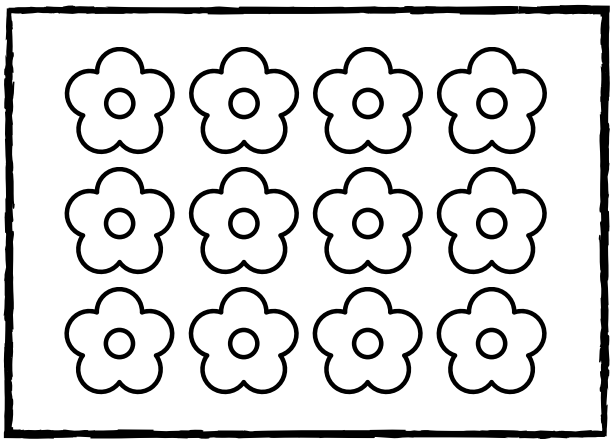

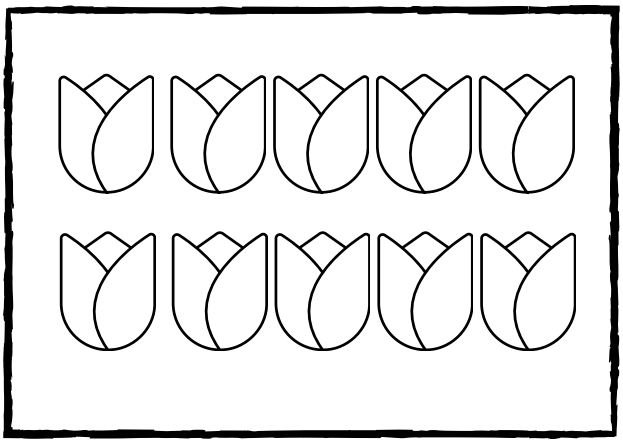

Nesneleri sayalım. Boşluklara “deste” ve “düzine” yazalım.

1 .....

1 .....

Aşağıda verilen kalplerin sayısını 1 desteye tamamlayalım.

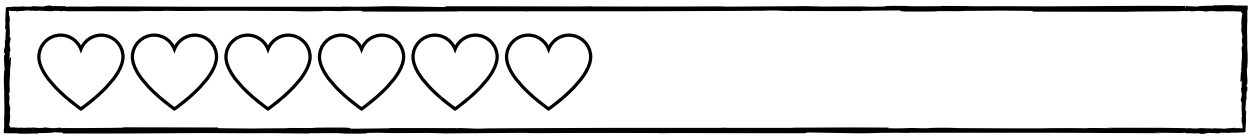

Aşağıda verilen topların sayısını 1 düzineye tamamlayalım.

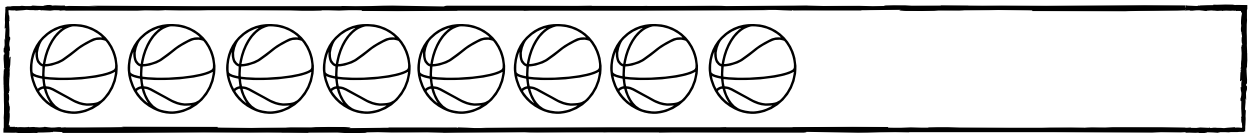

Aşağıda verilen işlemleri yapalım.

1 destenin 5 fazlası

2 destenin 8 fazlası

28

24

15

19

1 düzinenin 7 fazlası

3 destenin 6 eksiği